Adding by making 10

1. Write how many nuts there are in total to answer the question.

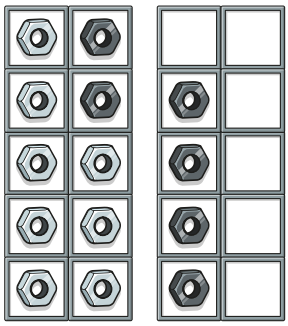

8 + 6 = 14

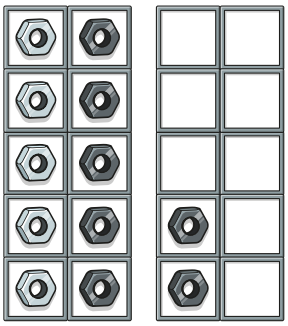

5 + 7 = ☐

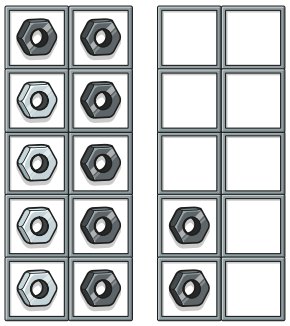

4 + 8 = ☐

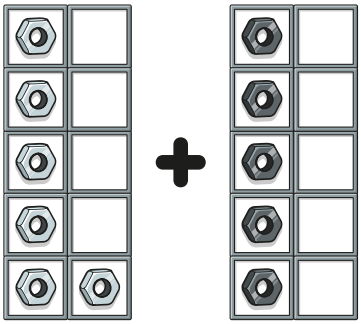

6 + 5 = ☐

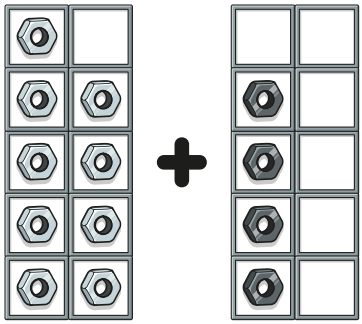

9 + 4 = ☐

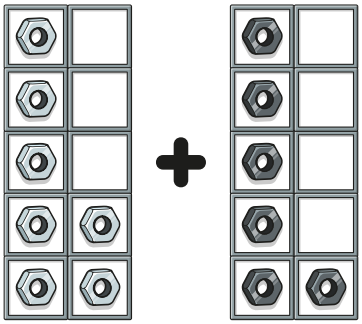

7 + 6 = ☐

2. Colour in the number of blocks that are being added.

Then answer the question.

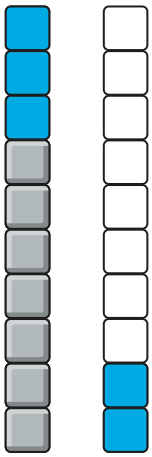

7 + 5 = 12

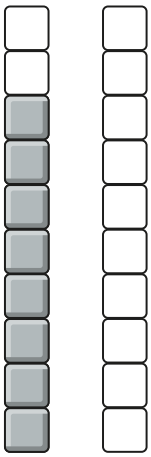

8 + 4 = ☐

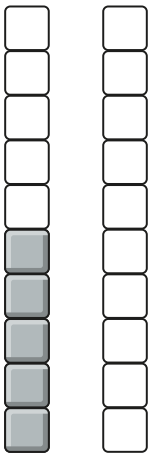

5 + 6 = ☐

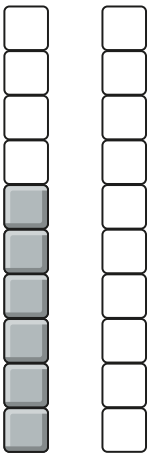

6 + 8 = ☐

© Maths Circle Ltd 2020

3. Circle 10 sticks to make a bundle.

Write the missing number.

Draw the missing sticks.

Write answer.

6 + 7	=	10 + 3	= 13
8 + 3	=	10 + ...	=
6 + 6	=	10 + ...	=
7 + 4	=	10 + ...	=
5 + 8	=	10 + ...	=

© Maths Circle Ltd 2020

Adding by making 10

1. Write how many nuts there are in total to answer the question.

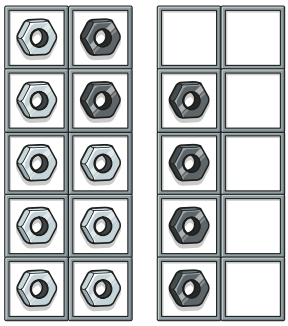

8 + 6 = 14

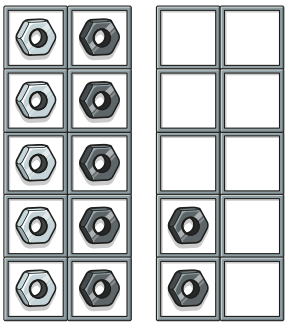

5 + 7 = 12

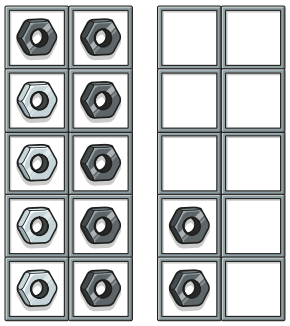

4 + 8 = 12

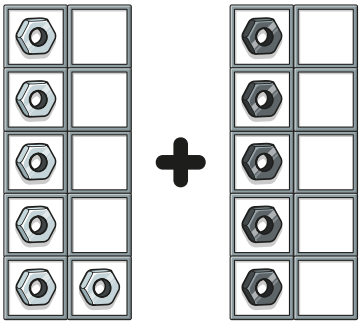

6 + 5 = 11

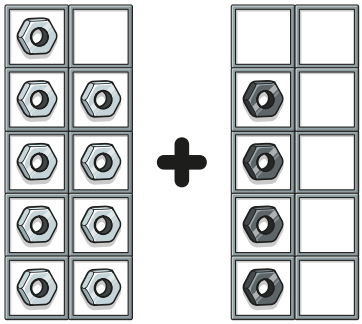

9 + 4 = 13

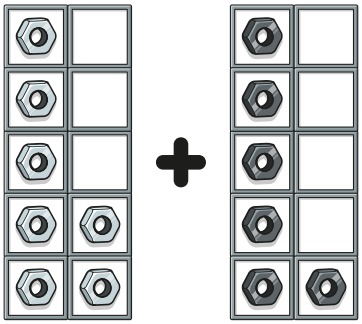

7 + 6 = 13

2. Colour in the number of blocks that are being added.

Then answer the question.

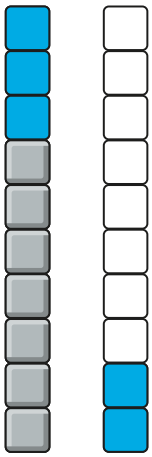

7 + 5 = 12

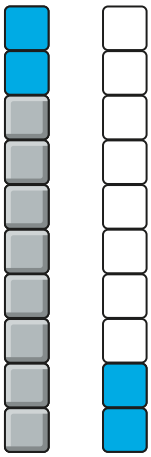

8 + 4 = 12

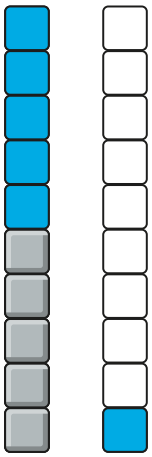

5 + 6 = 11

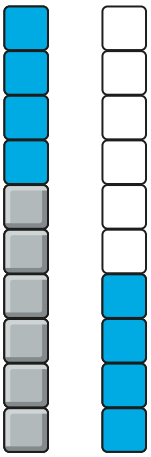

6 + 8 = 14

© Maths Circle Ltd 2020

3. Circle 10 sticks to make a bundle.

Write the missing number.

Draw the missing sticks.

Write answer.

6 + 7	=	10 + 3	= 13
8 + 3	=	10 + 1	= 11
6 + 6	=	10 + 2	= 12
7 + 4	=	10 + 1	= 11
5 + 8	=	10 + 3	= 13

© Maths Circle Ltd 2020